Lesson 6 WORD PROBLEMS -- TIME BEFORE!

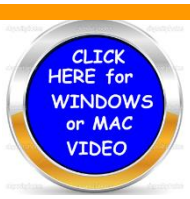

NAME _____

Directions: Answer each question listed below. You will discover the answers have been listed to the right. Write the correct answer in the space provided. The answers are for time before what is listed on the clock except the first question. When finished working continue playing the video to be provided with the answers.

TIMES ARE BEFORE!

A

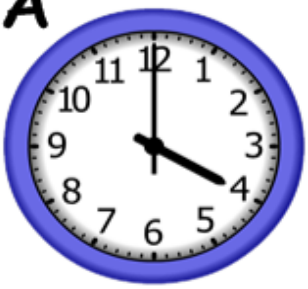

1. What time is on the clock? ____
2. What time will it be 2 hours? ____
3. What time will it be 6 hours? ____
4. What time will it be 30 minutes? ____
5. What time will it be 1 hour? ____
6. What time will it be 1 hour & 30 minutes? ____

ANSWERS

10:00
2:00
4:00
3:30
3:00
2:30

B

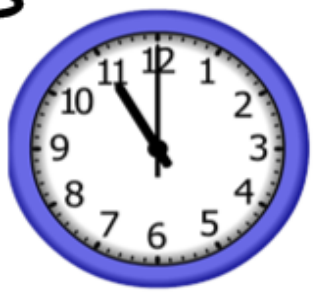

1. What time is on the clock? ____
2. What time will it be 2 hours? ____
3. What time will it be 7 hours? ____
4. What time will it be 30 minutes? ____
5. What time will it be 1 hour? ____
6. What time will it be 1 hour & 30 minutes? ____

4:00
10:00
11:00
9:30
10:30
9:00

C

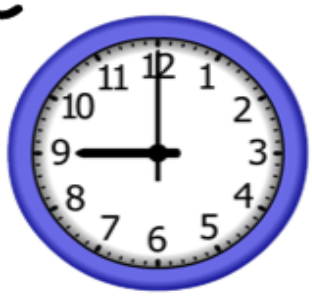

1. What time is on the clock? ____
2. What time will it be 2 hours? ____
3. What time will it be 7 hours? ____
4. What time will it be 30 minutes? ____
5. What time will it be 1 hour? ____
6. What time will it be 1 hour & 30 minutes? ____

2:00
8:00
9:00
8:30
7:30
7:00

D

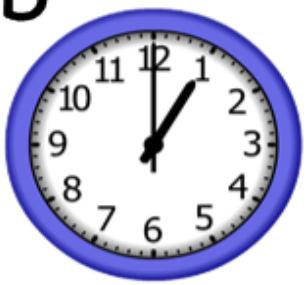

1. What time is on the clock? ____
2. What time will it be 2 hours? ____
3. What time will it be 6 hours? ____
4. What time will it be 30 minutes? ____
5. What time will it be 1 hour? ____
6. What time will it be 1 hour & 30 minutes? ____

7:00
12:00
11:00
11:30
1:00
12:30