Name: _____

Use your math strategies to complete the Number Picture Puzzles.

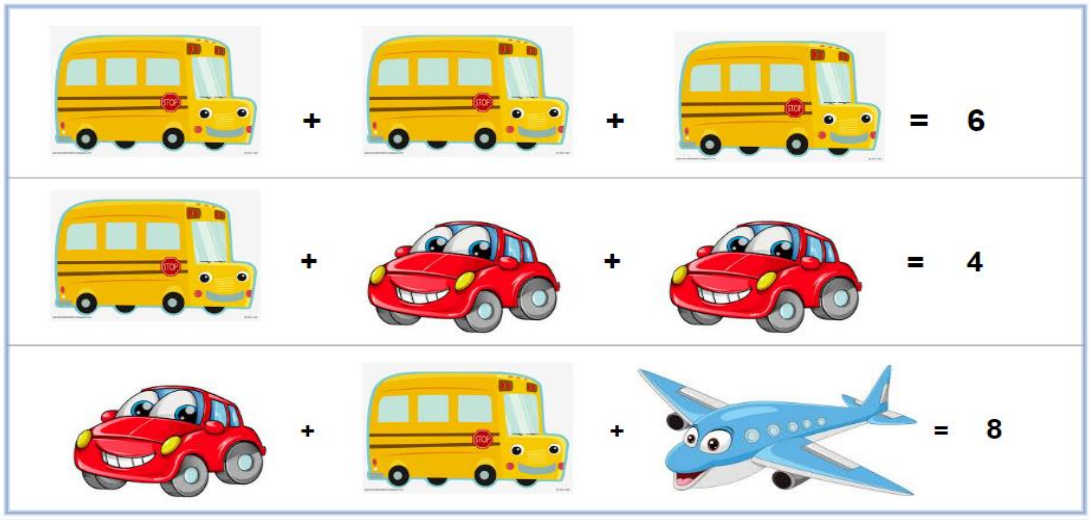

What is the value of each of the following?

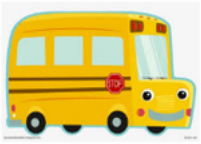 =_____ 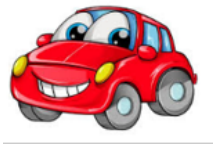 =_____ 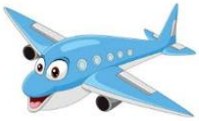 =_____

==========

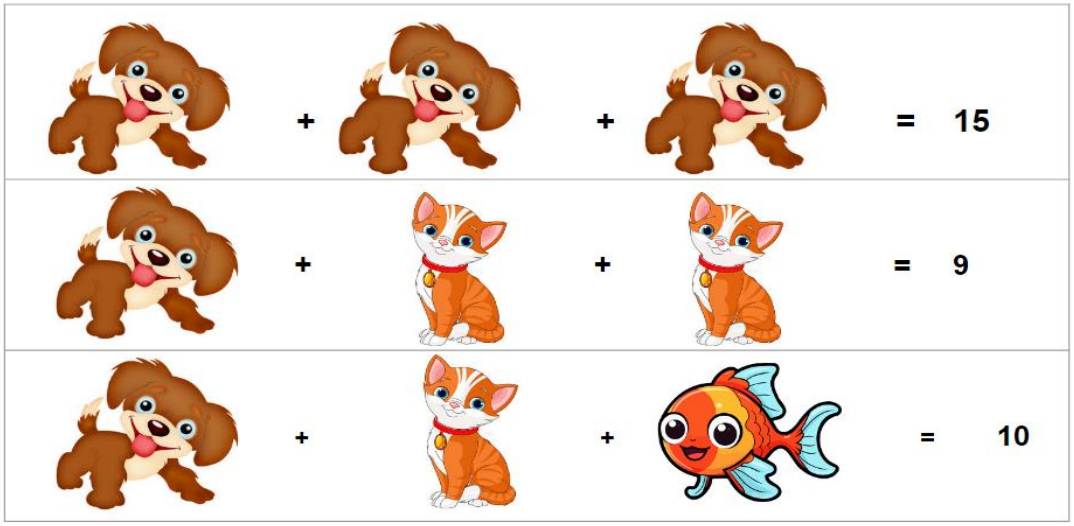

What is the value of each of the following?

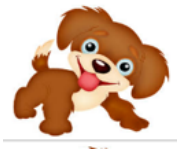 =_____ 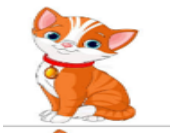 =_____ 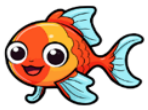 =_____